Timed Extended Constructed Response (ECR) Task—Grade 1 February
1.NBT.2, 1.NBT.3

Name: _____ Date: _____

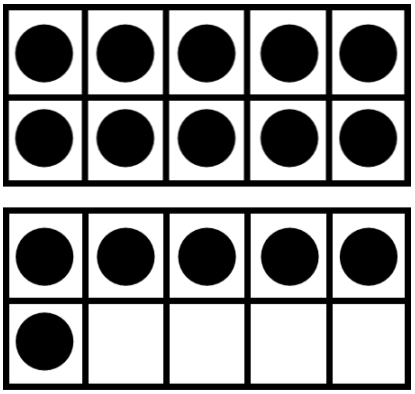

Part A

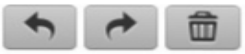

What number is shown by the ten frames?
Describe the groups that you see?

Enter your answer in the space provided.

Part B

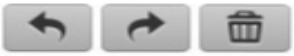

Compare the numbers below using the symbols <, >, or =

Draw the correct symbol in each circle provided.

19 ◯ 40 12 ◯ 12

17 ◯ 14 13 ◯ 33

ANSWER KEY

Rubric Part A	
Score	**Description**
2	Student response includes the following components: • Computation component Correct answer, 16 • Reasoning Component I see one ten and 6 ones in 16.
1	Student response contains 1 correct component
0	Student response is incorrect or irrelevant.

Rubric Part B	
Score	**Description**

3	Student response includes the following components:
	
	• Computation component
	  ○ Correct answers for all 4 comparisons:
	  ▪ $19 < 40$
	  ▪ $12 = 12$
	  ▪ $17 > 14$
	  ▪ $13 < 33$

2	Student response contains 3 correct comparisons.
1	Student response contains 1 or 2 correct comparisons.
0	Student response contains 0 correct comparisons or irrelevant.

Glow	Grow